I NUMERI 1 2 3	**DA**	**1** 1	**A**	**10** 10

IL NUMERO #	**ZERO** 0	**È** =	**NIENTE**
QUANTI ?	**OGGETTI?**		
LA MATITA	**È** =	**UNA** 1	

QUANTE 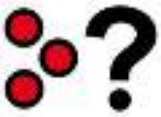	MATITE? 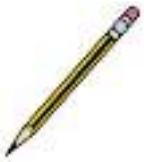	
1 MATITA 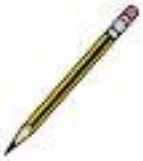	1 MATITA 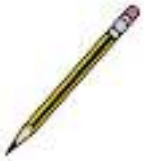	
LE MATITE 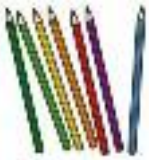	SONO =	2 2
QUANTE 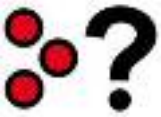	MELE? 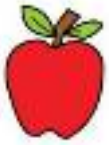	
1 MELA 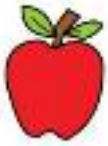	1 MELA 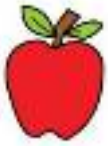	1 MELA 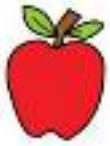
LE MELE 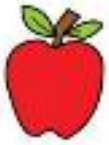	SONO =	3 3

QUANTE

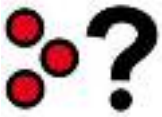

FARFALLE?

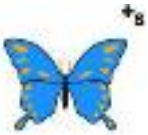

1 FARFALLA

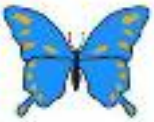

1 FARFALLA

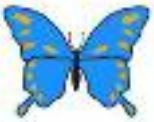

1 FARFALLA

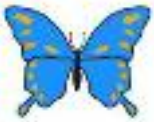

1 FARFALLA

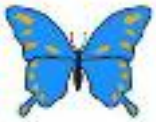

LE FARFALLE

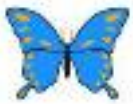

SONO

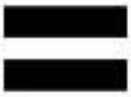

4

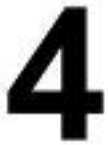

QUANTI

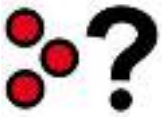

FIORI?

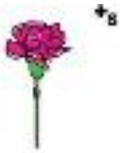

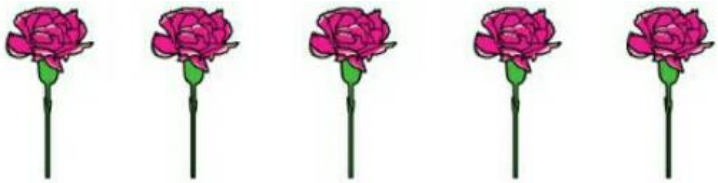

I FIORI

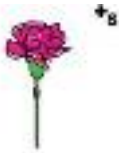

SONO

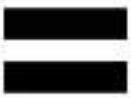

5

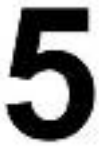

QUANTE

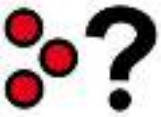

FARFALLE?

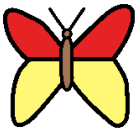

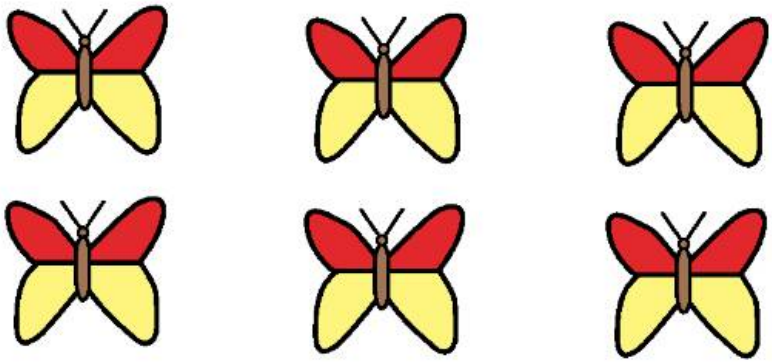

LE FARFALLE

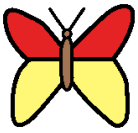

SONO

=

6

6

QUANTE

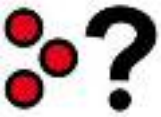

FARFALLE?

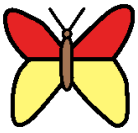

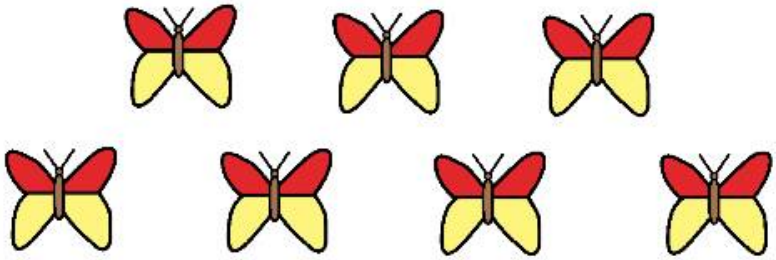

LE FARFALLE

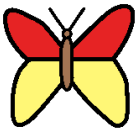

SONO

=

7

7

QUANTI

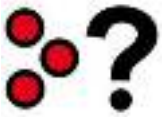

FIORI?

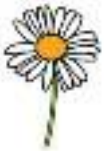

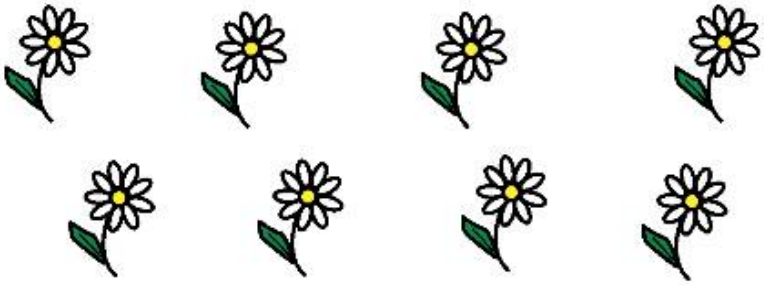

I FIORI

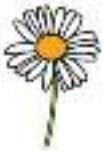

SONO

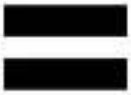

8

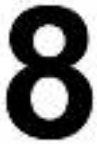

QUANTI

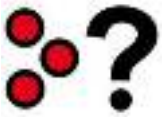

OGGETTI?

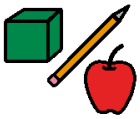

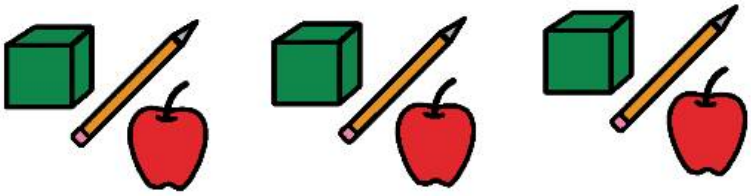

GLI OGGETTI

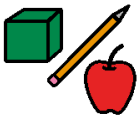

SONO

=

9

9

QUANTI

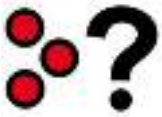

PULCINI?

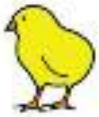

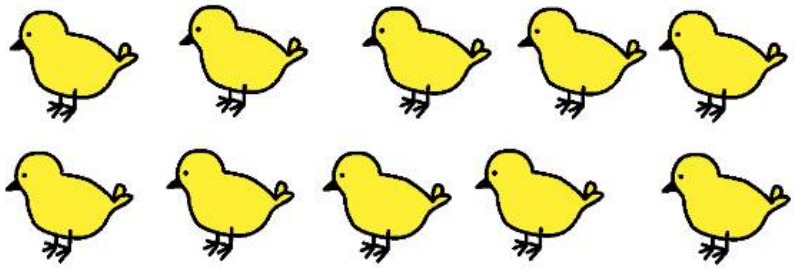

I PULCINI

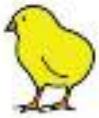

SONO

=

10

10

VERIFICA

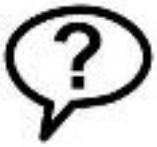

QUANTE

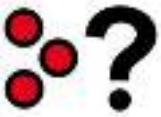

SONO

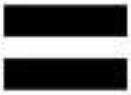

LE MATITE?

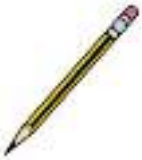

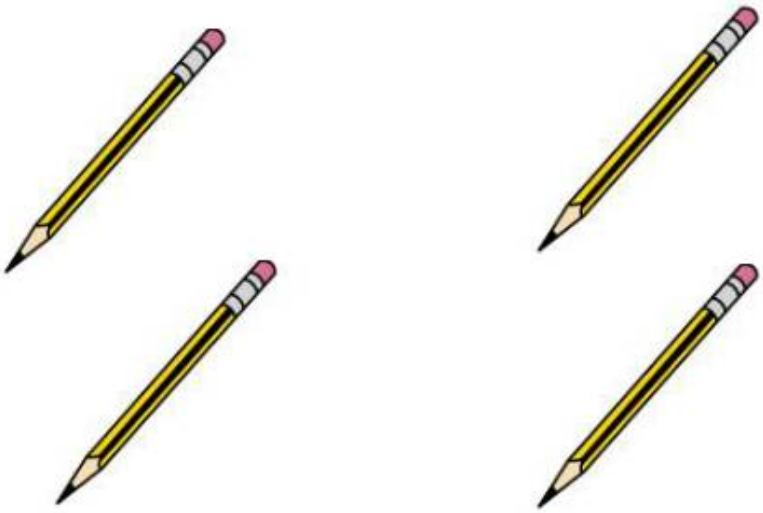

2

2

5

5

4

4

3

3

QUANTI

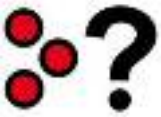

SONO

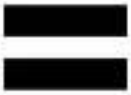

I FIORI?

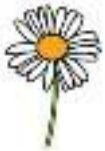

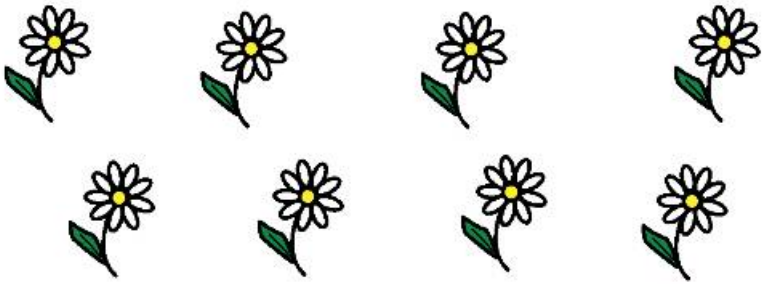

9

5

7

8

QUANTE

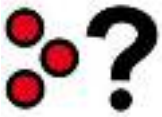

SONO

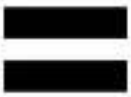

LE MELE?

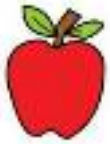

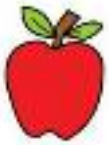

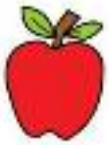

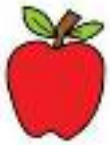

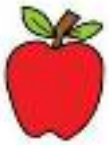

6

6

4

4

3

3

5

5

QUANTI

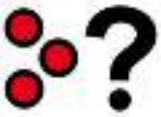

SONO

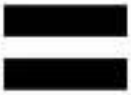

I PULCINI?

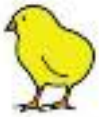

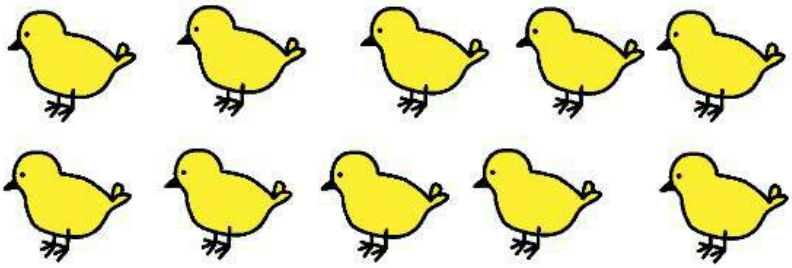

8

8

7

7

9

9

10

10

QUANTE

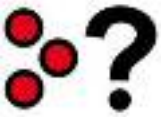

SONO

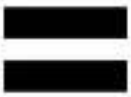

LE FARFALLE?

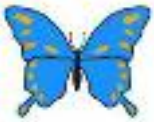

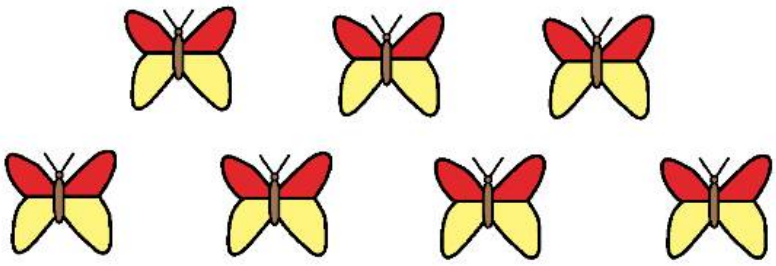

7

2

9

4

QUANTI

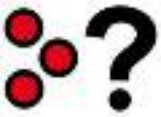

SONO

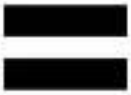

GLI OGGETTI?

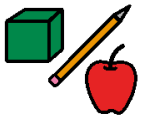

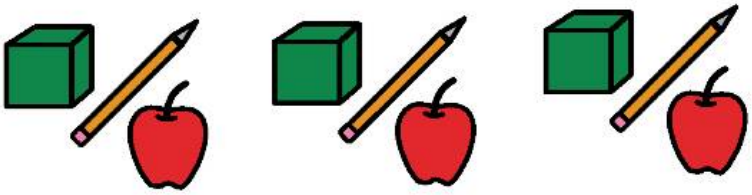

4

4

9

9

8

8